Name: _____ Date: _____

Subtracting within 5

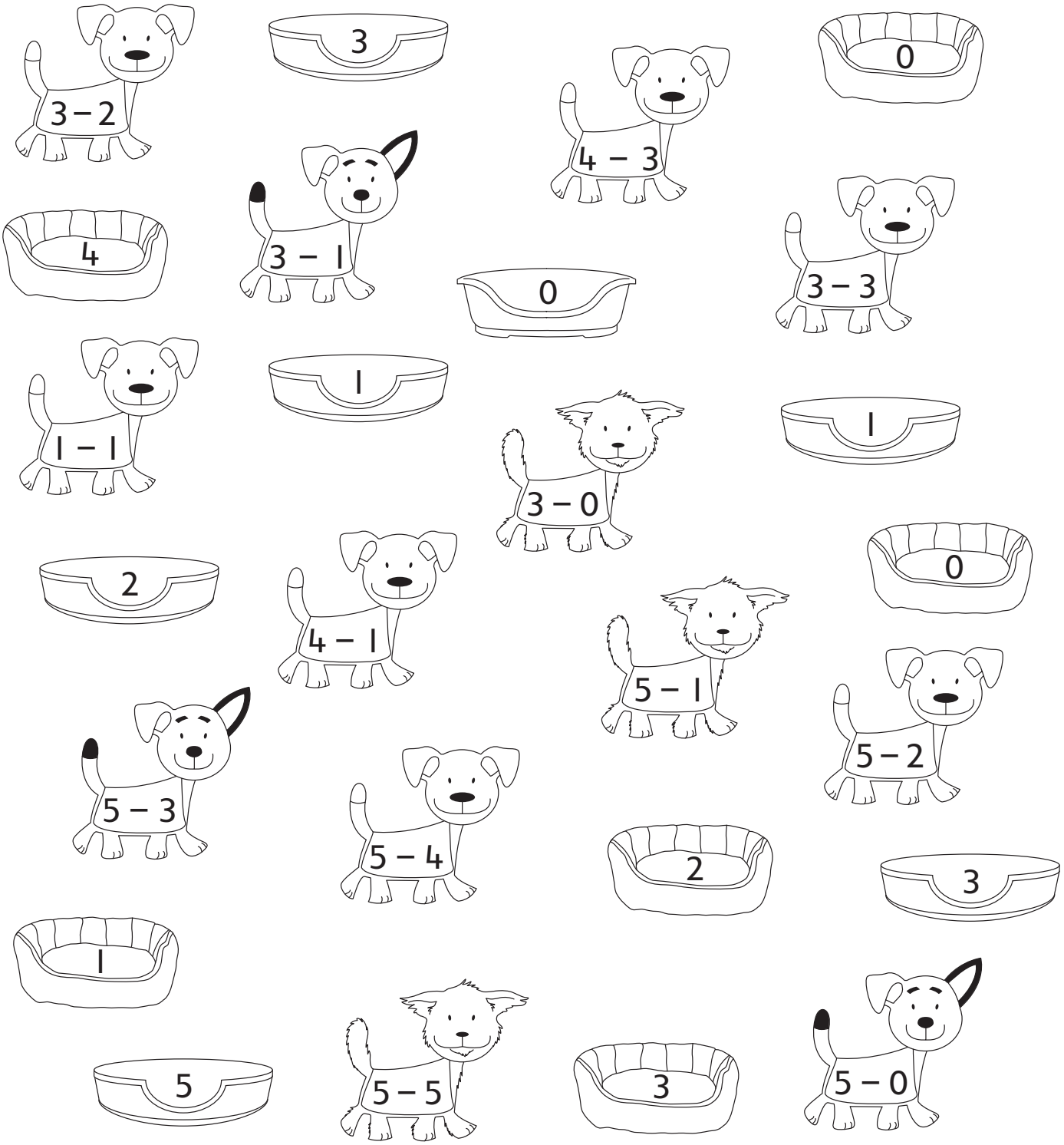

- Find the answer to each take away.
- Join the puppy to the answer on the basket.

I know all subtraction facts up to 5.

How did you do?